


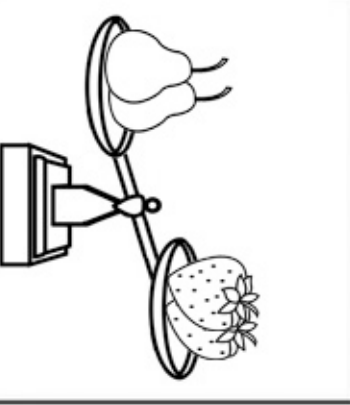



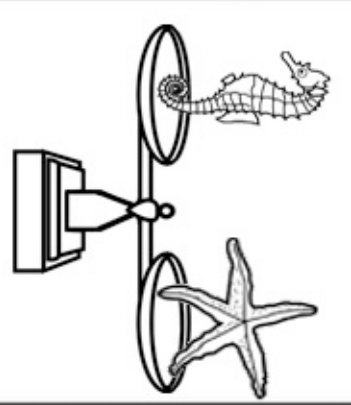
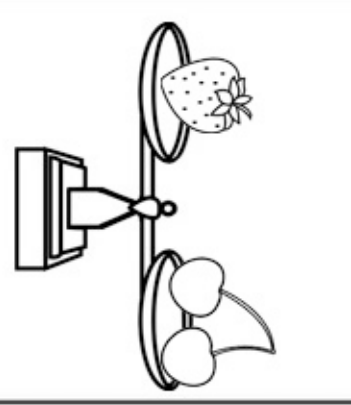













RAZONAMIENTO LÓGICO

Nombre: _____

Fecha: _____

Siguiendo el orden lógico de arriba a abajo averigua cuál es el que pesa más. Señala con una flecha el lugar que ocupará cada uno en los platillos de la balanza.

| | | | | |
|---|--|---|--|--|
|  |  |  |  |  |
|  |  |  |  |  |
|  |  |  |  |  |
|  |  |  |  |  |