Fracciones

Nombre: _____ Fecha: _____

Colorea de la cantidad indicada y, a continuación, responde.

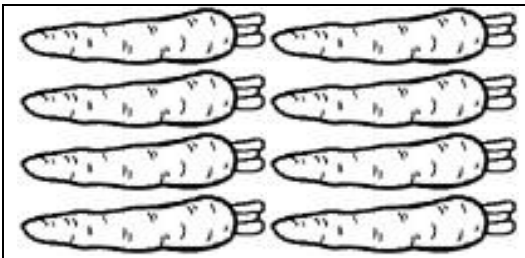 $\frac{1}{4}$	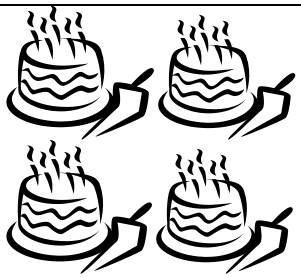 $\frac{1}{2}$
$\frac{1}{4}$ de 8 =	$\frac{1}{2}$ de 4 =
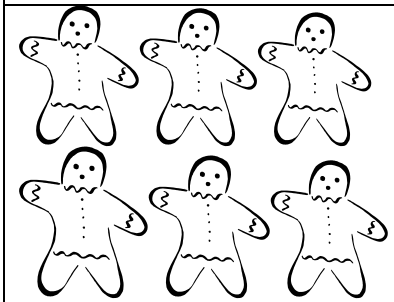 1/3	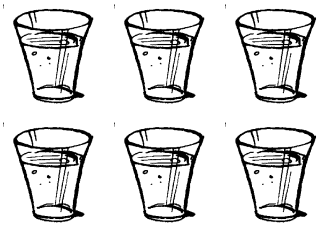 $\frac{1}{2}$
1/3 de 6 =	$\frac{1}{2}$ de 6 =

Colorea:

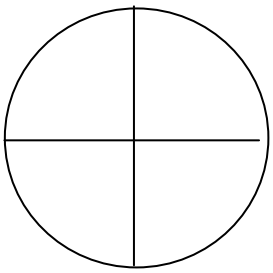 $\frac{1}{2}$	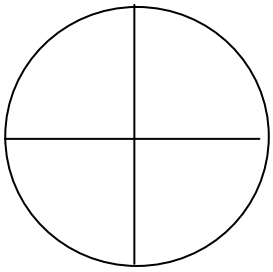 $\frac{1}{4}$
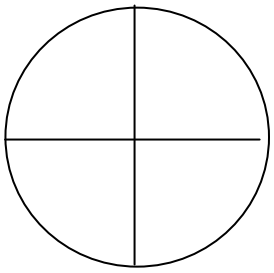 $\frac{3}{4}$	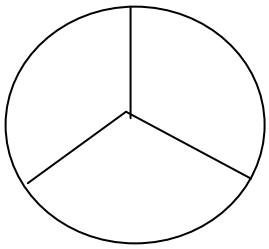 1/3