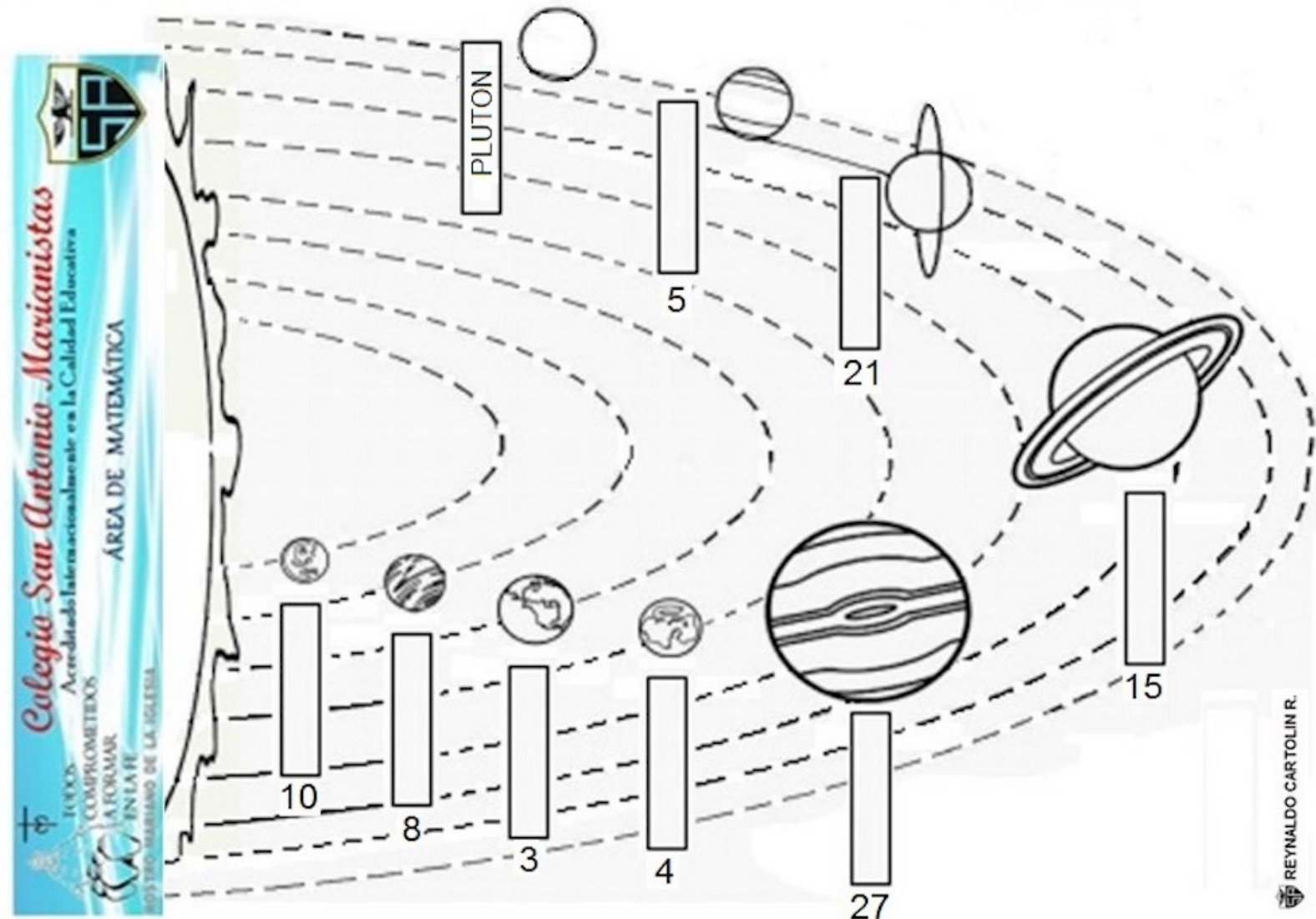
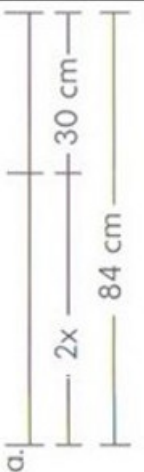
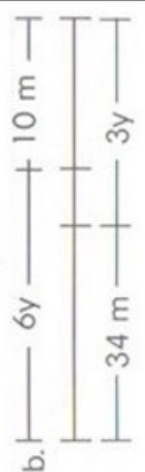

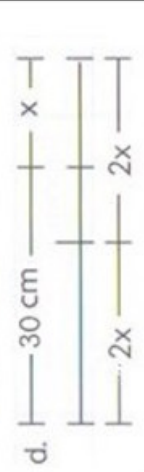
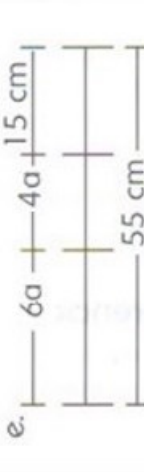

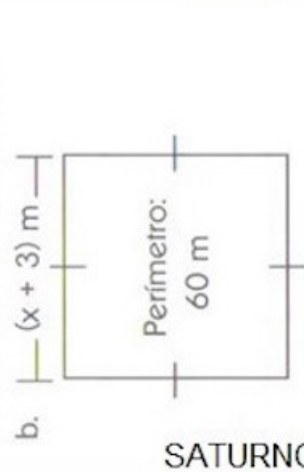
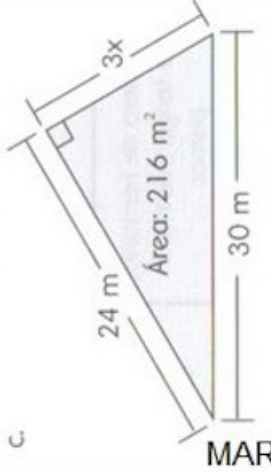


# PLANETAS DEL SISTEMA SOLAR (SEGMENTOS)



REYNALDO CARTOLIN R.

<p>El valor de "x"</p> <p>a. </p> <p>JUPITER</p>	<p>El valor de "y"</p> <p>b. </p> <p>VENUS</p>	<p>El valor de "x"</p> <p>c. </p> <p>URANO</p>	<p>El valor de "x"</p> <p>d. </p> <p>MERCURIO</p>
<p>El valor de "a"</p> <p>e. </p> <p>TIERRA</p>	<p>La base del rectángulo mide:</p> <p>a. </p> <p>NEPTUNO</p>	<p>El lado del cuadrado mide:</p> <p>b. </p> <p>SATURNO</p>	<p>La altura del triángulo es</p> <p>c. </p> <p>MARTE</p>